Name: _____

Welche Zahl fehlt im Rechenhaus? Schreibe.

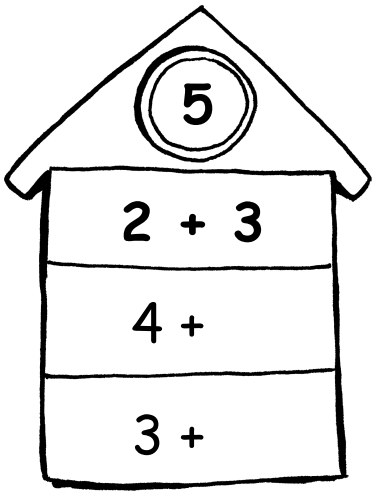

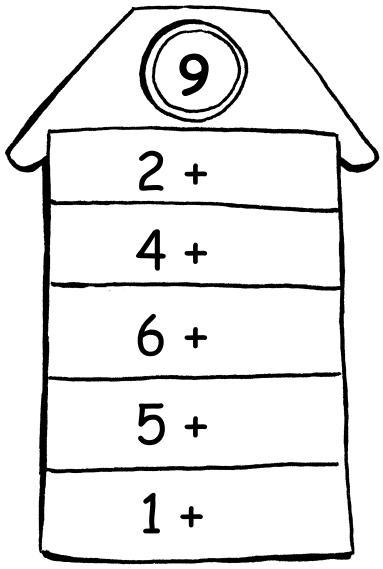

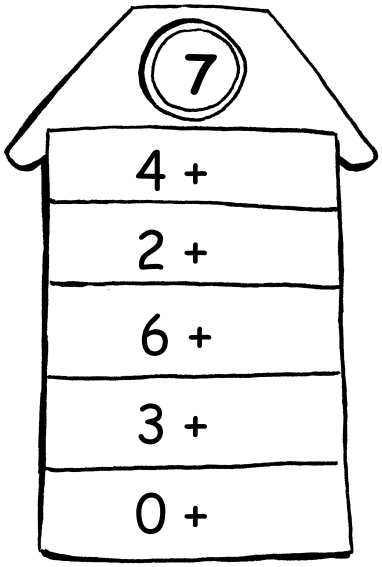

Finde eigene Aufgaben. Schreibe sie in das Rechenhaus.

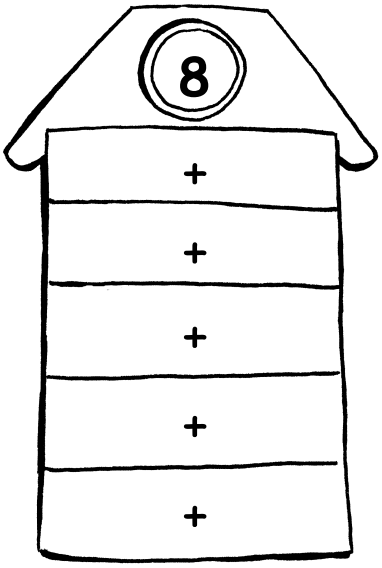

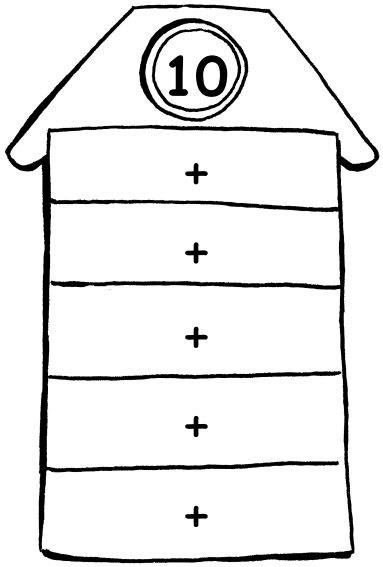

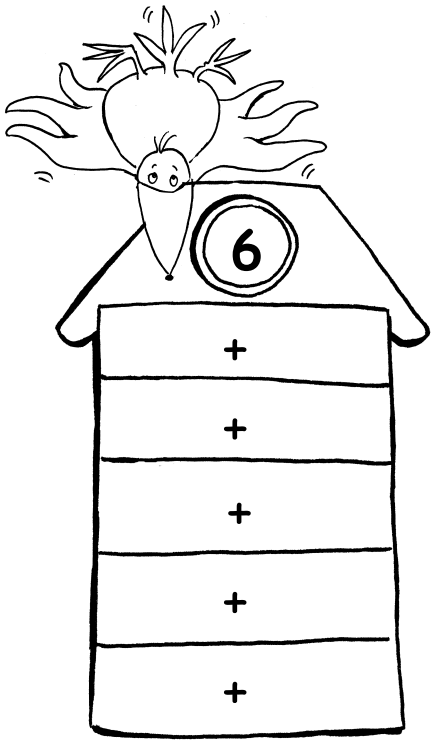

© Persen Verlag

Name: _____

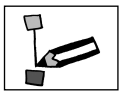
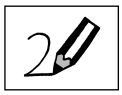

Verbinde die kleine und die große Aufgabe. Rechne.

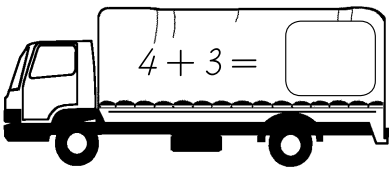

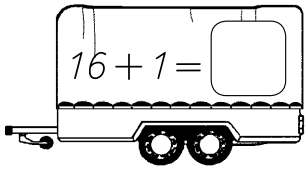

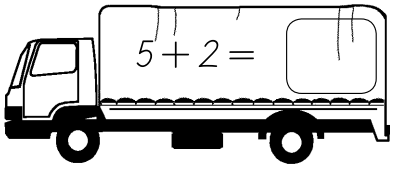

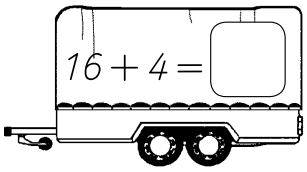

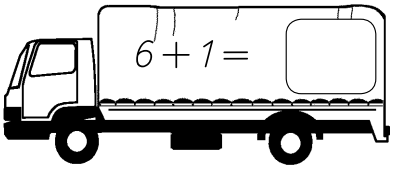

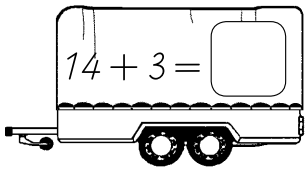

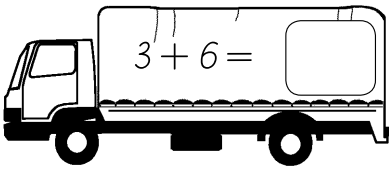

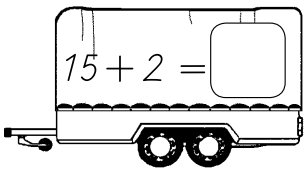

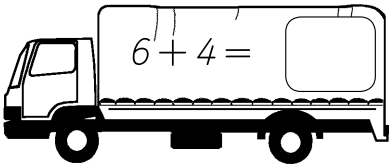

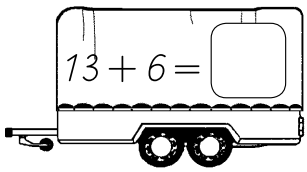

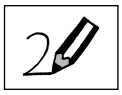

Rechne.

11	+	7	=	
13	+	4	=	

14	+	5	=	
17	+	2	=	

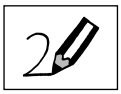

Trage die fehlenden Zahlen ein.

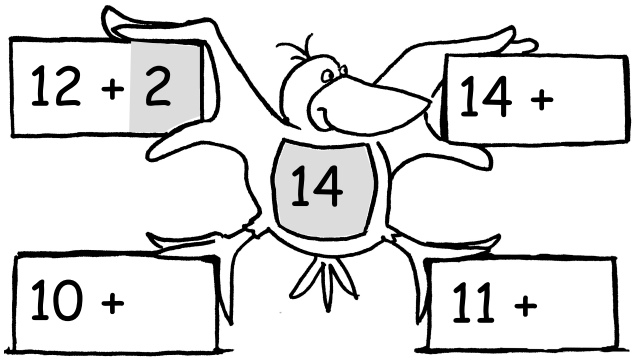

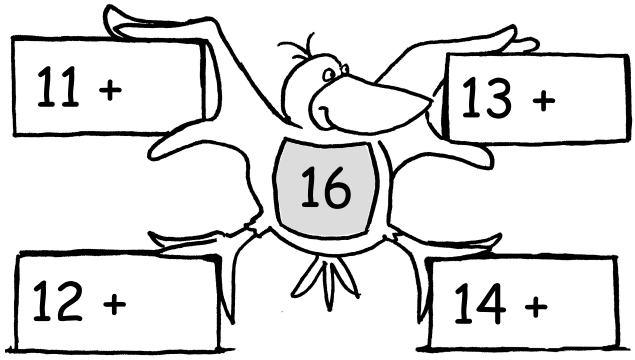

© Persen Verlag

Name: _____

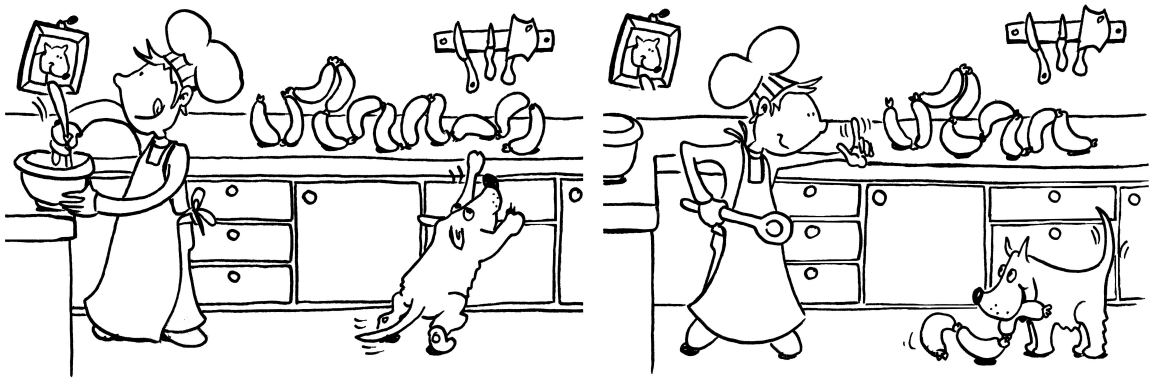

Wie heißt die Rechnung zu der Rechengeschichte?

			=	

Rechne.

Was fällt dir auf?

14	–	5	=	
13	–	5	=	
12	–	5	=	
11	–	5	=	
10	–	5	=	

15	–	5	=	
15	–	6	=	
15	–	7	=	
15	–	8	=	
15	–	9	=	

20	–	5	=	
19	–	4	=	
18	–	3	=	
17	–	2	=	
16	–	1	=	

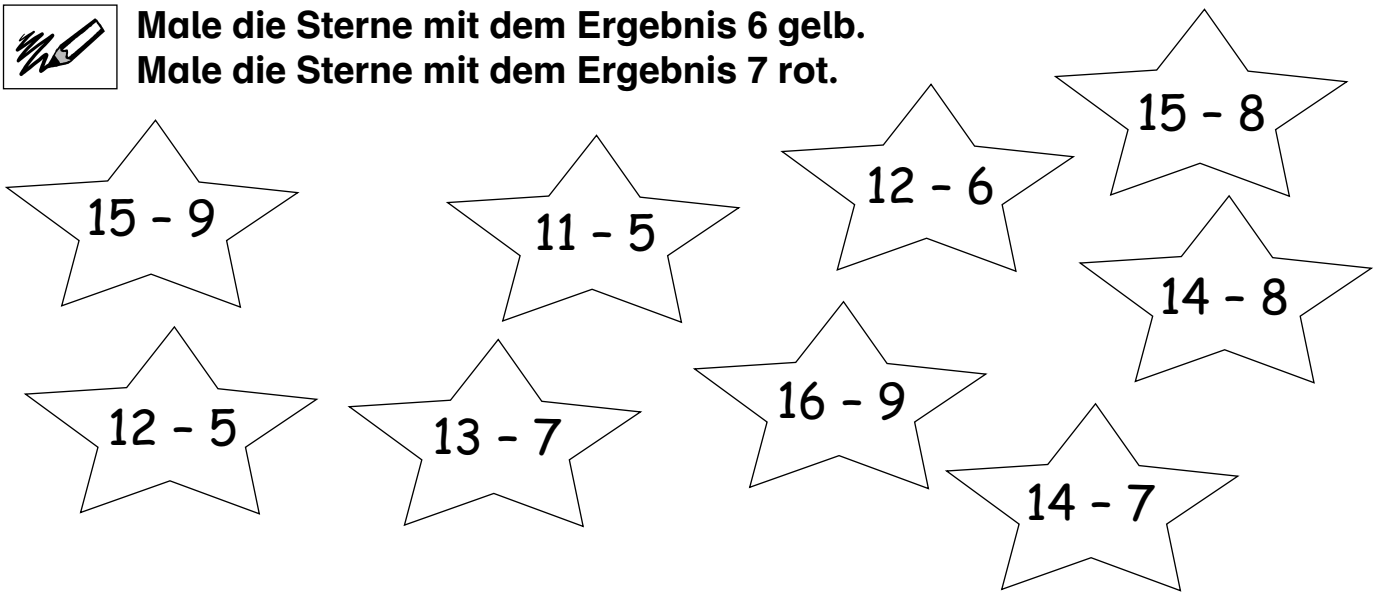

Male die Sterne mit dem Ergebnis 6 gelb.
Male die Sterne mit dem Ergebnis 7 rot.

© Persen Verlag